Growing Patterns

Draw the picture that comes next in each growing pattern.

1)

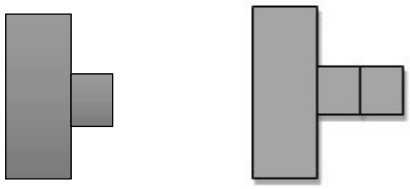

2)

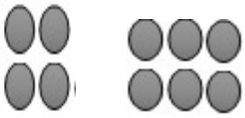

3)

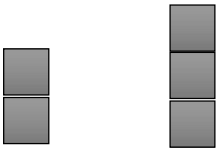

4)

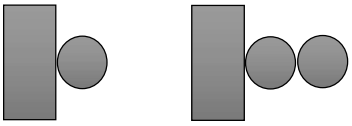

5)

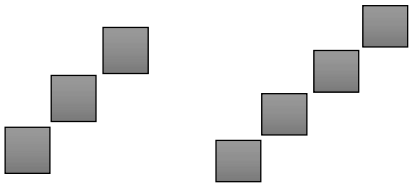

Answers of Worksheets

Growing patterns

1)

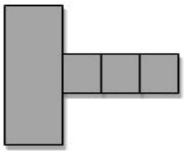

2)

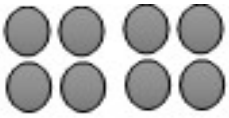

3)

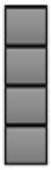

4)

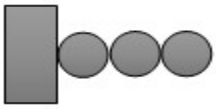

5)

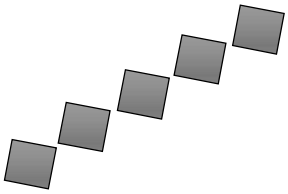