Count Vertices, Edges, and Faces

	Shape	Number of edges	Number of faces	Number of vertices
1)	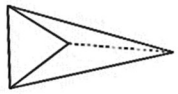	_____	_____	_____
2)	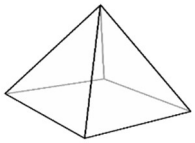	_____	_____	_____
3)	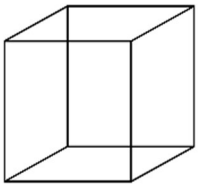	_____	_____	_____
4)	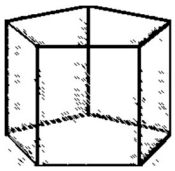	_____	_____	_____
5)	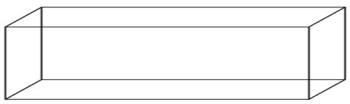	_____	_____	_____
6)	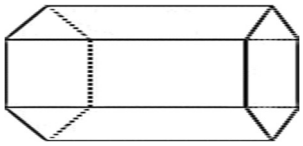	_____	_____	_____

Answers of Worksheets

Count Vertices, Edges, and Faces

Shape	Number of edges	Number of faces	Number of vertices
1) 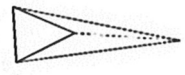	6	4	4
2) 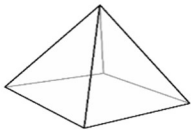	8	5	5
3) 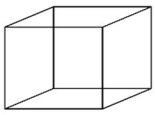	12	6	8
4) 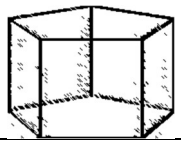	15	7	10
5) 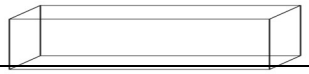	12	6	8
6) 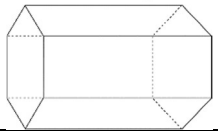	18	8	12